Name_____

Exponential Growth

2^{-4}

2^{-3}

2^{-2}

2^{-1}

2^{0}

2^{1}

2^{2}

2^{3}

2^{4}